ANGLE PRACTICE #1 **NAME:**

1

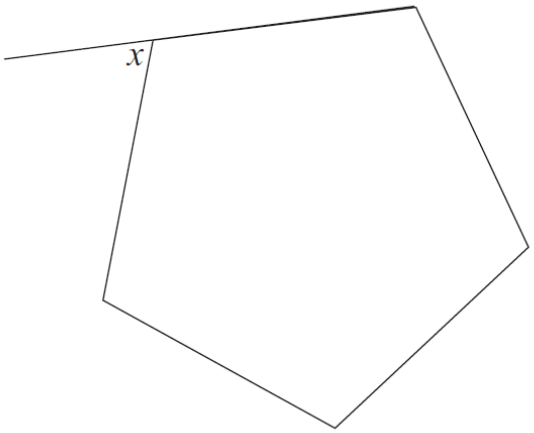

A regular pentagon is shown below.

What is the value of x?

2

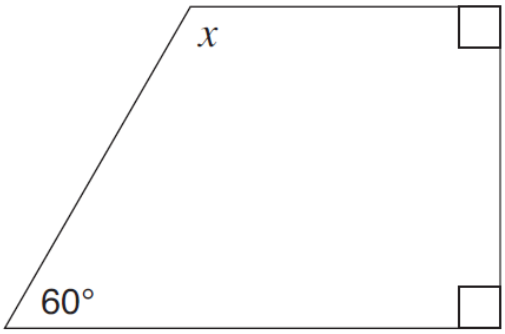

Consider the diagram below.

What is the value of x?

3

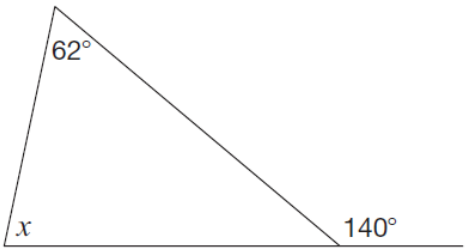

What is the value of x in the diagram below?

4

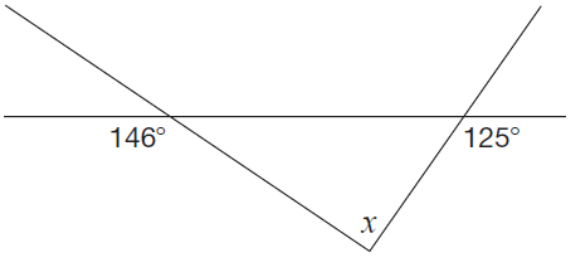

What is the value of x in the diagram below?